Kindergarten, Day 7 Math

Directions: You will use a ten-frame to add to find how many in all.

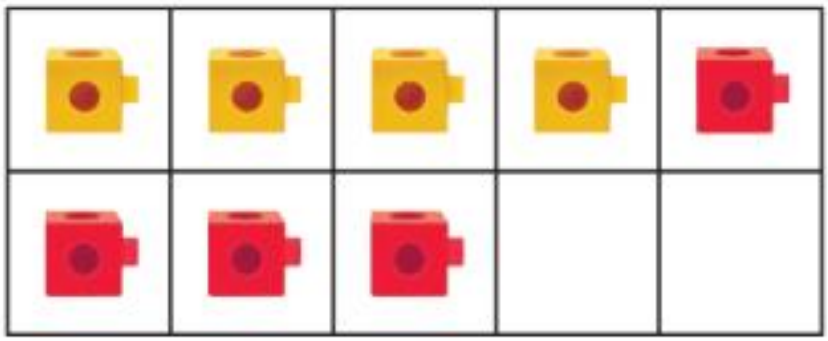

4 + _____ = _____

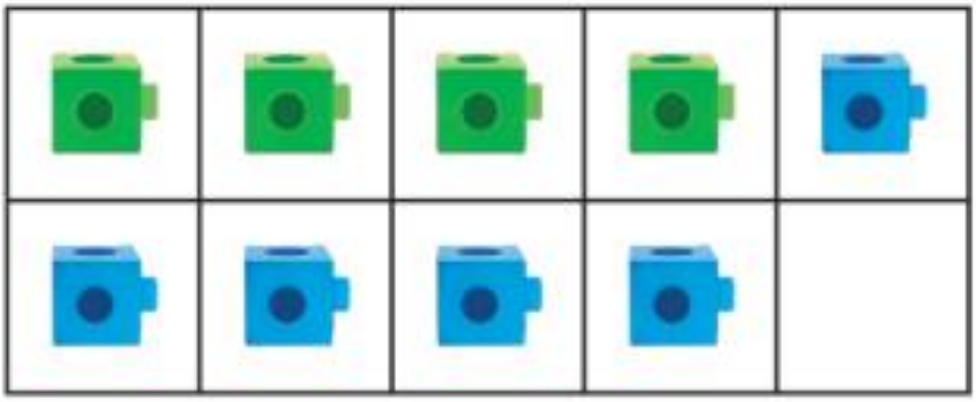

4 + _____ = _____

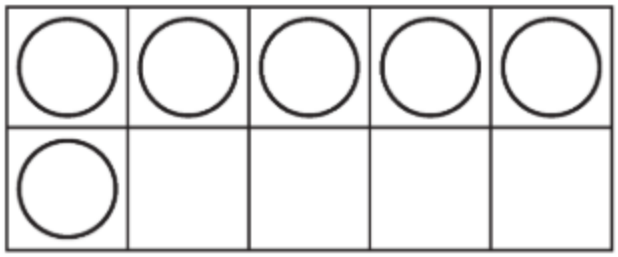

3 + _____ = _____

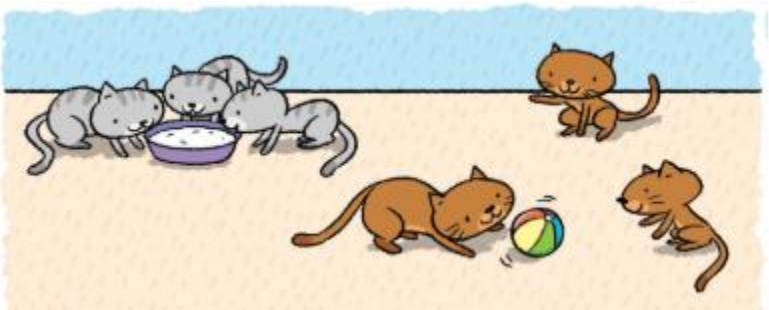

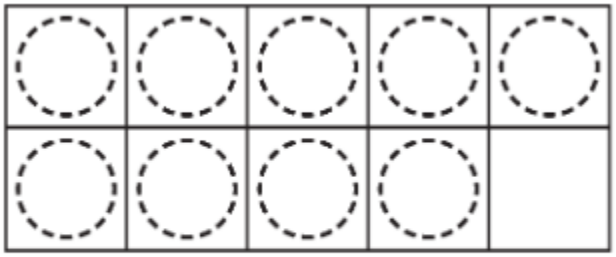

6 + _____ = _____

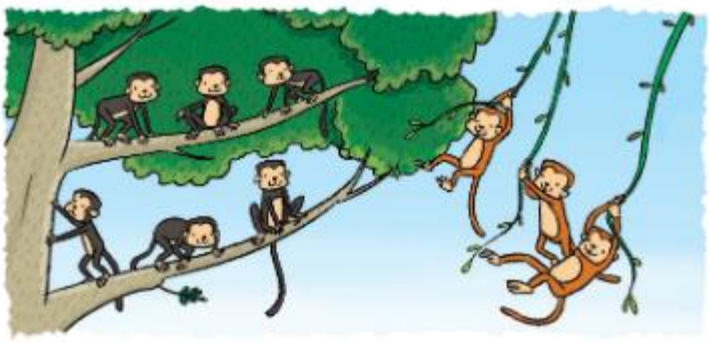

_____

Directions: You will make your own ten-frame picture to tell how many in all.

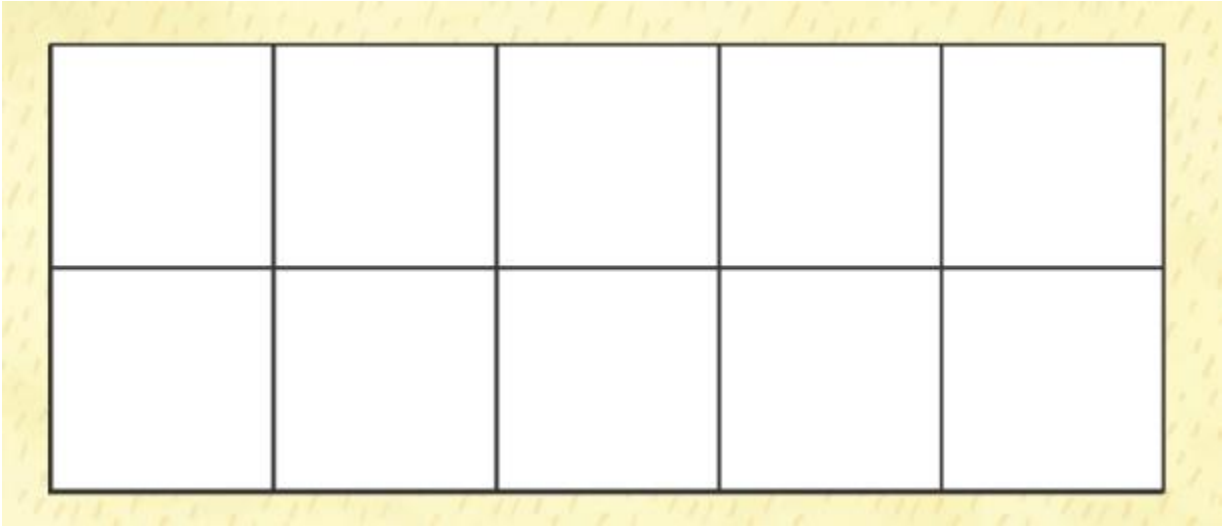

_____ + _____=_____

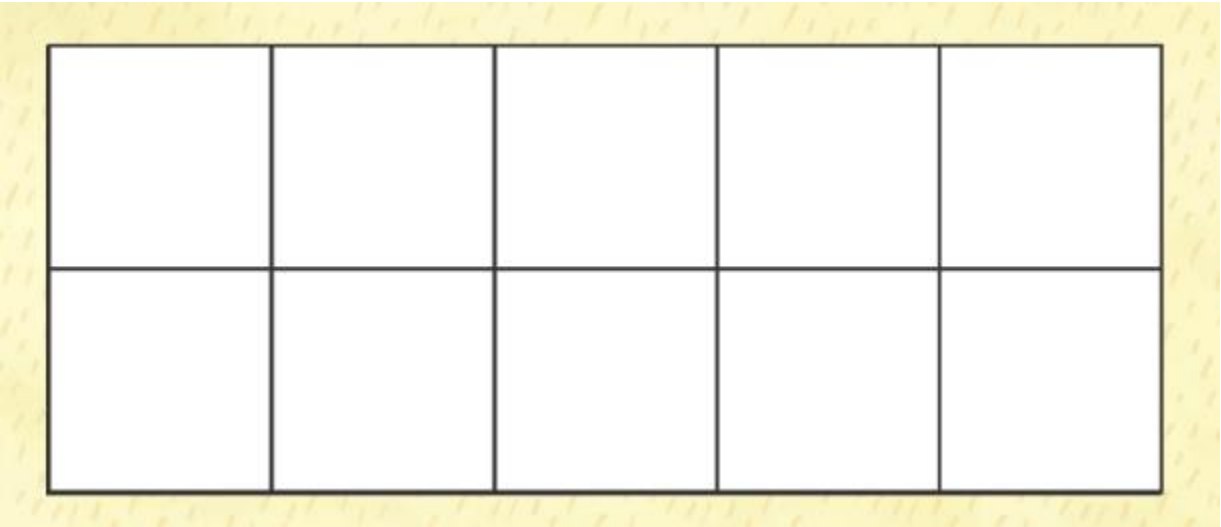

_____ + _____=_____